Read and Interpret Pie Charts

1.

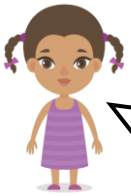

Some pupils were asked to name their favourite children's author.

Less than a quarter of the children surveyed chose female authors as their favourite.

Astrid

Is Astrid correct?

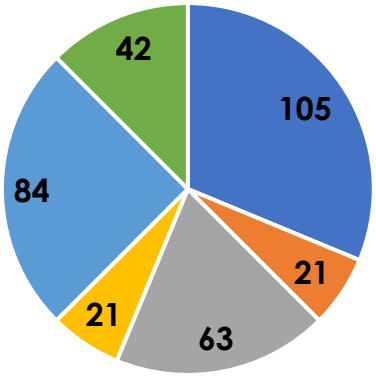

Favourite Authors

- Desmond Williams 105
- Jenny Wilfred 21
- Jeff Cooney 63
- Sally Blackworth 21
- Ronald Duckfield 84
- Adam Hourglass 42

2. The nationalities of employees at two companies are shown in the pie charts below. The same number of people were asked at both companies. How many more Russian employees does Zip Ltd have?

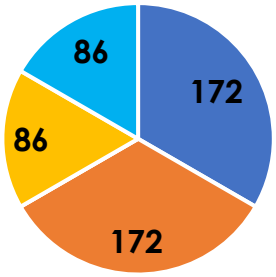

Countries of Birth – Trek Ltd

- UK 172
- France 172
- Russia 86
- Malta 86

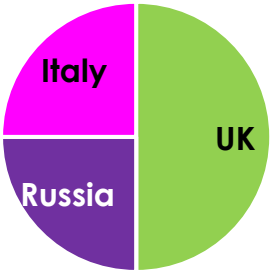

Countries of Birth – Zip Ltd

- UK
- Russia
- Italy

3.

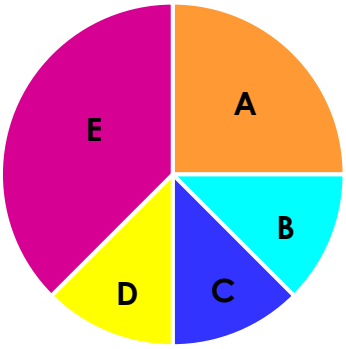

Each person who attended a food festival in London was asked to choose their preferred Mediterranean food. Fill in any missing labels.

Favourite Mediterranean Food

- A. Grilled Swordfish
- B.
- C. Moroccan Meatballs
- D. Chicken Wraps
- E. Lamb Kebabs

Favourite Mediterranean Food	Number of People
Grilled Swordfish	
Spanish Omelette	98
Moroccan Meatballs	98
Chicken Wraps	98
Lamb Kebabs	
	784

© Classroom Secrets Limited 2020