Pie Charts with Percentages

1.

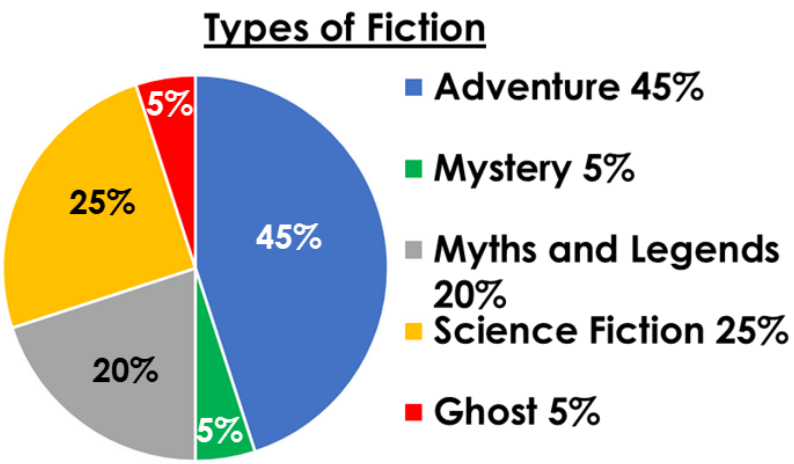

True or false? Out of the 200 children that voted, 15 more children liked science fiction than myths and legends. Show your working out.

2. 120 children voted for their favourite type of TV programme. Who is correct?

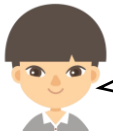

Cheng: 25 children voted for comedy.

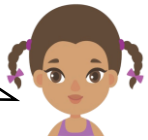

Nadia: 42 children voted for sports.

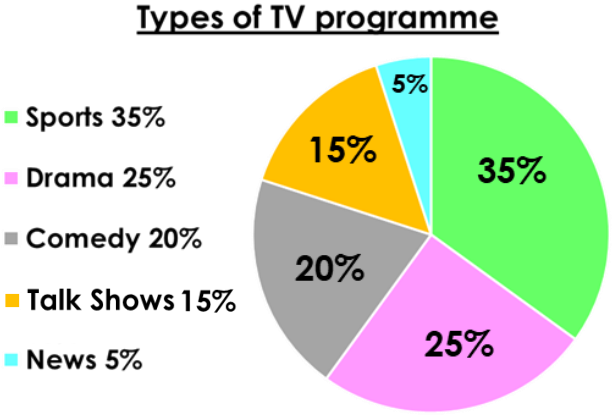

3.

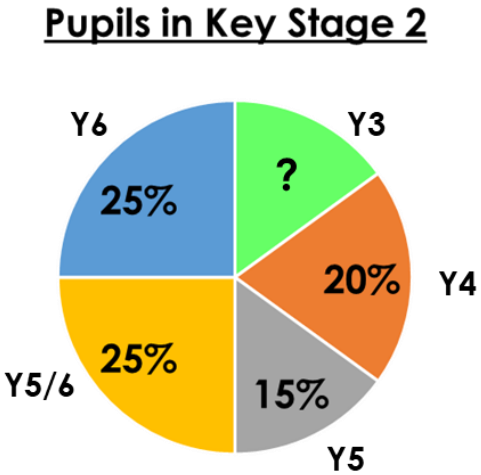

There are 180 pupils in Key Stage 2. Fill in the missing percentage and work out how many children are in each year group. Show your working out.

Percentage of pupils in Year 3 = ☐

© Classroom Secrets Limited 2020