# Negative Numbers

**1. Work out the answers to the calculations below and place them in the correct columns.**

| | | |
|---|---|---|
| -3 + 9 | -10 – 16 | -2 + 18 |
| 3 – 12 | -17 + 2 | -9 – 4 |

| -10 or below | Between 0 and -10 | 0 or above |
|---|---|---|
| | | |

**2.**

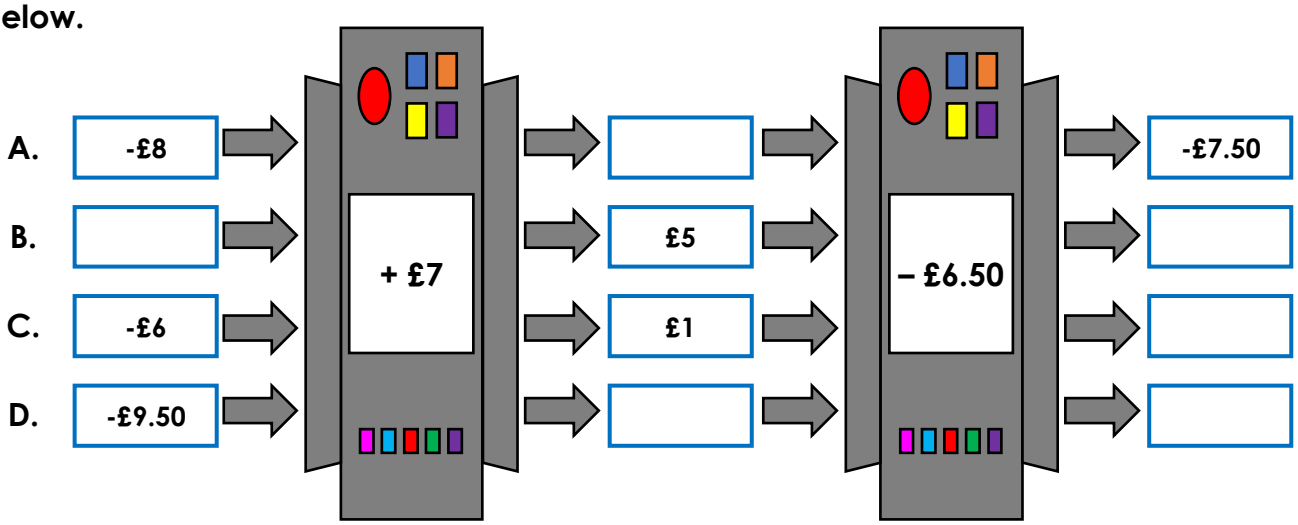

**A bank has installed some function machines. Find the missing amounts of money below.**

**3.**

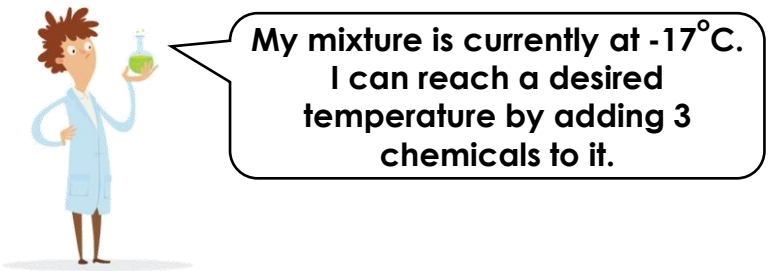

**Dr Banner is trying to get a mixture to reach a temperature between 5°C and 12°C. Is he correct? Find combinations to prove your answer.**

| Chemical A | Chemical B | Chemical C | Chemical D | Chemical E | Chemical F |
|---|---|---|---|---|---|
| + 2°C | + 11°C | + 7°C | + 4°C | + 13°C | + 9°C |


Visit kids.classroomsecrets.co.uk for online games to support learning.
Join our Group: Coronavirus Home Learning Support for Teachers and Parents
© Classroom Secrets Limited 2020