Homework/Extension
Step 1: Measure Perimeter

National Curriculum Objectives:

Mathematics Year 5: (5M7a) Measure and calculate the perimeter of composite rectilinear shapes in centimetres and metres

Differentiation:

Questions 1, 4 and 7 (Varied Fluency)
Developing Tick the shapes that have a given perimeter by measuring the perimeter of regular shapes with up to four sides measured in whole centimetres.
Expected Tick the shapes that have a given perimeter by measuring the perimeter of regular and rectilinear shapes measured in whole centimetres.
Greater Depth Tick the shapes that have a given perimeter by measuring the perimeter of rectilinear shapes measured in whole and half centimetres.

Questions 2, 5 and 8 (Varied Fluency)
Developing Use comparison symbols to complete a comparison statement about three regular shapes with up to four sides measured in whole centimetres.
Expected Use comparison symbols to complete a comparison statement about three regular and rectilinear shapes measured in whole centimetres.
Greater Depth Use comparison symbols to complete a comparison statement about three rectilinear shapes measured in whole and half centimetres.

Questions 3, 6 and 9 (Reasoning and Problem Solving)
Developing Consider if a statement is true by measuring and comparing the perimeters of two regular shapes of up to four sides measured in whole centimetres.
Expected Consider if a statement is true by measuring and comparing the perimeters of two rectilinear shapes measured in whole centimetres.
Greater Depth Consider if a statement is true by measuring and comparing the perimeters of two rectilinear shapes measured in whole and half centimetres.

More Year 5 Measure Perimeter resources.

Did you like this resource? Don't forget to review it on our website.

© Classroom Secrets Limited 2019

Measure Perimeter

1.

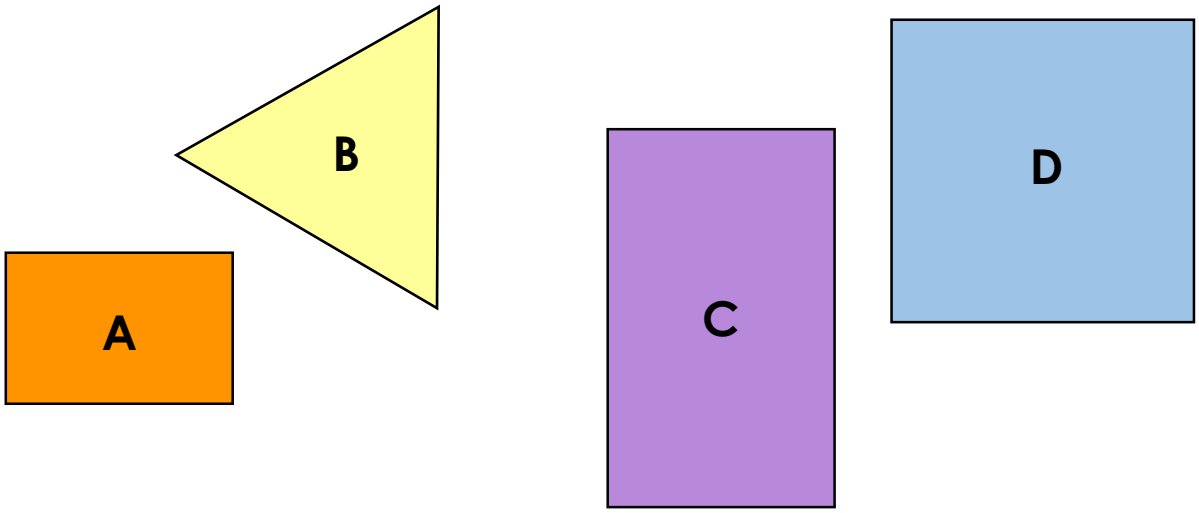

Tick the shapes with a perimeter of 16cm.

D

VF
HW/Ext

2.

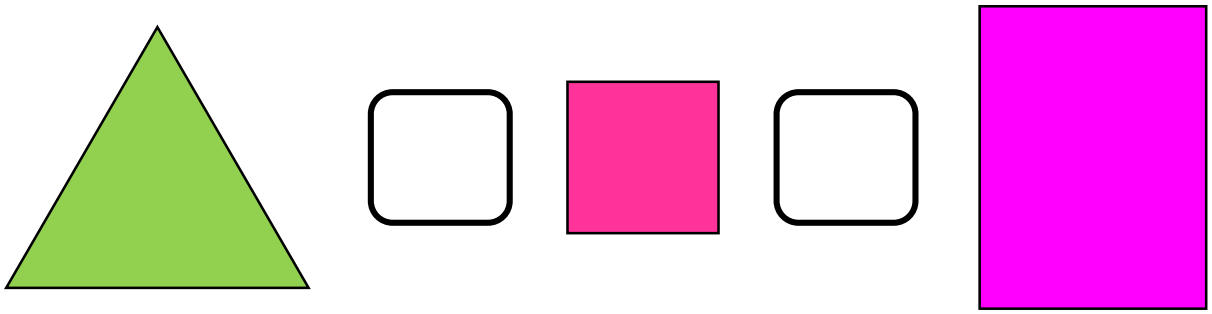

Use >, < or = symbols to complete the comparison statement about the perimeter of the three shapes below.

D

VF
HW/Ext

3.

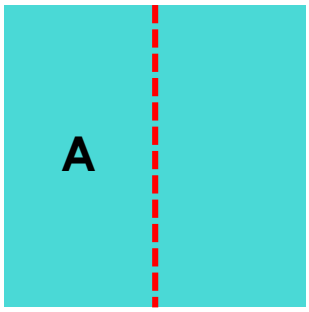

Ronnie cuts the shape below along the dotted line. He says that the perimeter of the new shape labelled A is half the size of the original perimeter.

Is Ronnie correct? Prove it by measuring the two perimeters.

D

RPS
HW/Ext

© Classroom Secrets Limited 2019

Measure Perimeter

4.

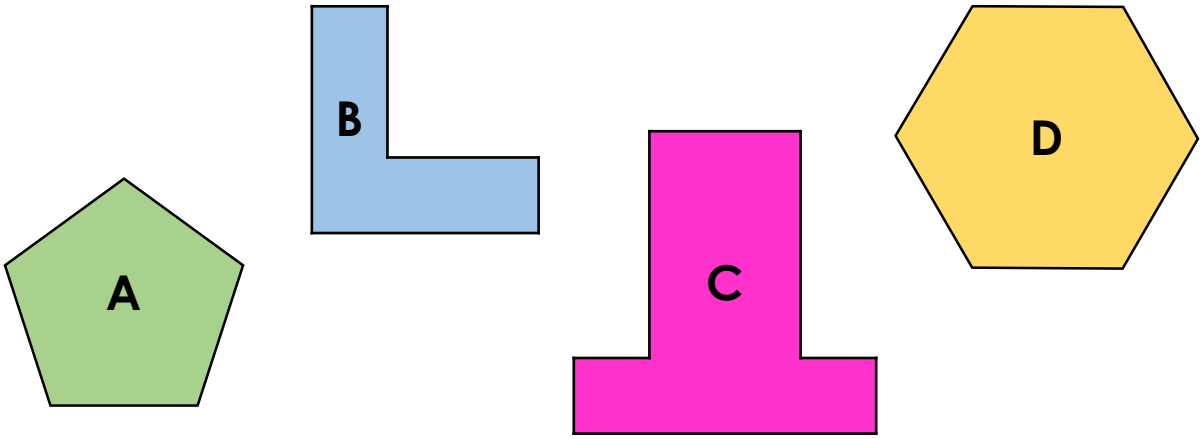

Tick the shapes with a perimeter of 12cm.

E

VF
HW/Ext

5.

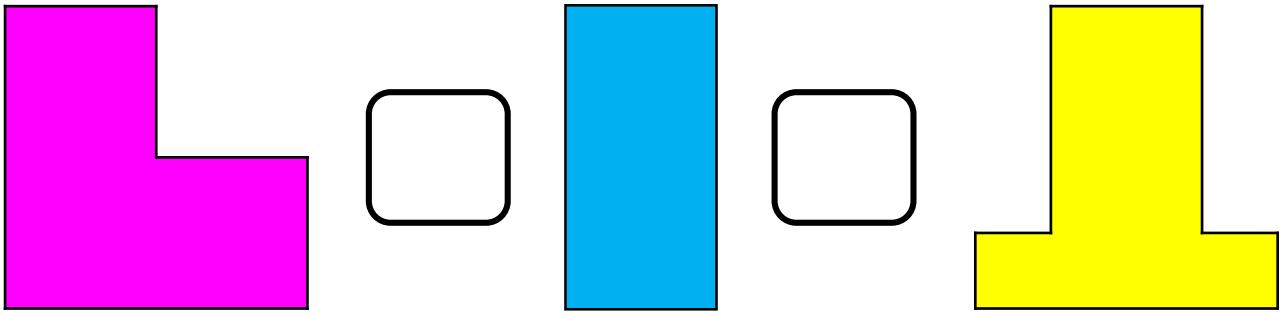

Use >, < or = symbols to complete the comparison statement about the perimeter of the three shapes below.

E

VF
HW/Ext

6.

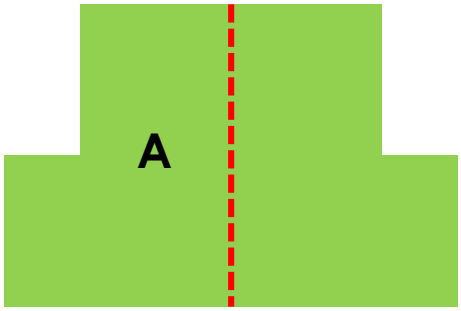

Sienna cuts the shape below along the dotted line. She says that the perimeter of the new shape labelled A is half the size of the original perimeter.

Is Sienna correct? Prove it by measuring the two perimeters.

E

RPS
HW/Ext

© Classroom Secrets Limited 2019

Measure Perimeter

7.

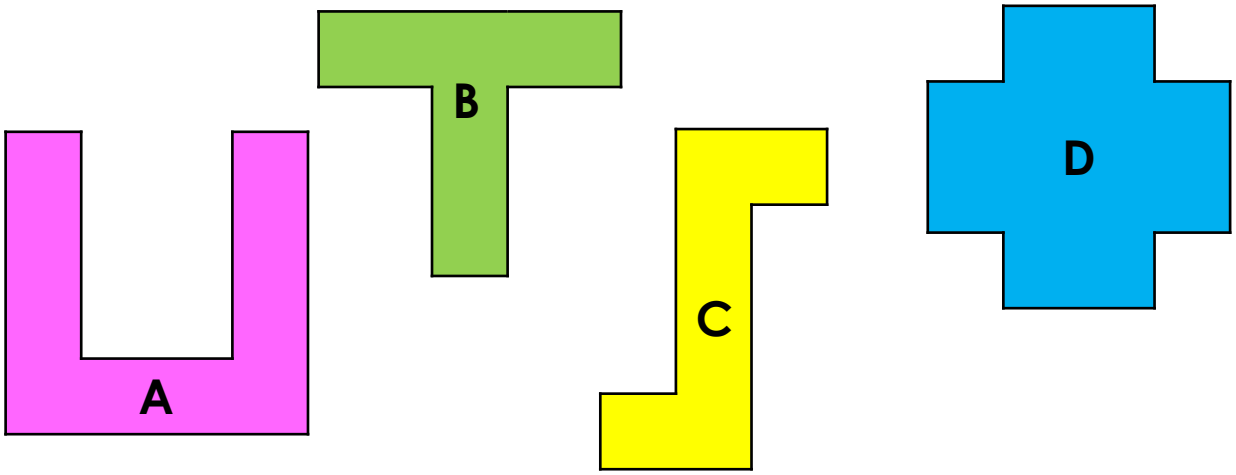

Tick the shapes with a perimeter of 15cm.

GD

VF
HW/Ext

8.

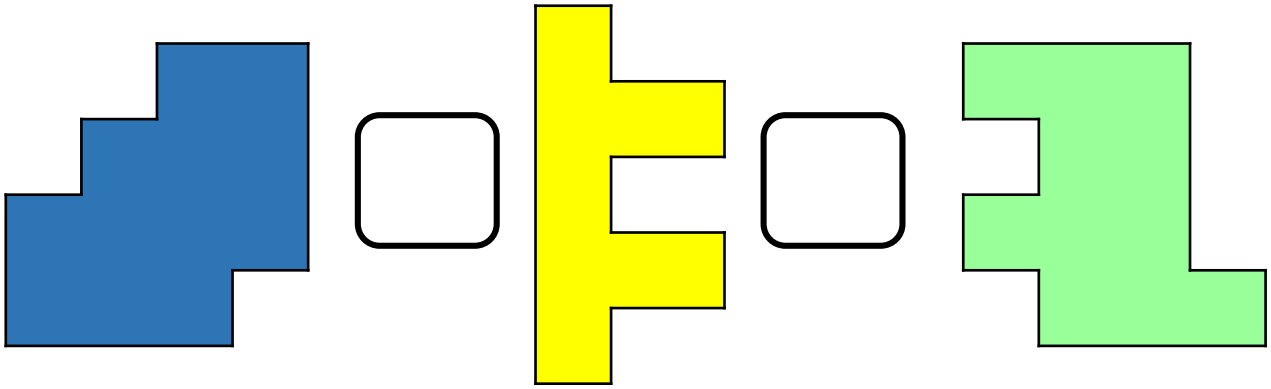

Use >, < or = symbols to complete the comparison statement about the perimeter of the three shapes below.

GD

VF
HW/Ext

9.

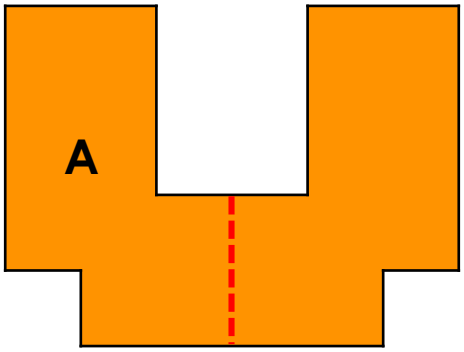

Lily cuts the shape below along the dotted line. She says that the perimeter of the new shape labelled A is half the size of the original perimeter.

Is Lily correct? Prove it by measuring the two perimeters.

GD

RPS
HW/Ext

© Classroom Secrets Limited 2019

Homework/Extension
Measure Perimeter

Developing

1. C, D
2. >, < (12cm > 8cm < 14cm)
3. No, Ronnie is not correct. The perimeter of the original shape is 16cm and the perimeter of shape A is 12cm. 12cm is not half of 16cm.

Expected

4. B, D
5. >, < (16cm > 12cm < 16cm)
6. No, Sienna is not correct. The perimeter of the original shape is 20cm and the perimeter of shape A is 14cm. 14cm is not half of 20cm.

Greater Depth

7. B, C
8. <, = (16cm < 18cm = 18cm)
9. No, Lily is not correct. The perimeter of the original shape is 26cm and the perimeter of shape B is 15cm. 15cm is not half of 26cm.

© Classroom Secrets Limited 2019