Tenths

1.

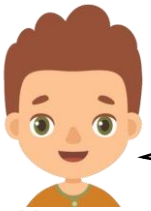

Magnus eats $\frac{4}{10}$ of a pizza and Lucy eats $\frac{3}{10}$ of the same pizza.

He says,

Magnus

Altogether, we have eaten $\frac{7}{10}$.

Is Magnus correct?

2. Brendan has made a representation of $\frac{3}{10}$.

A

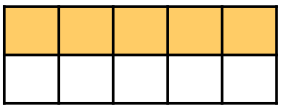

B

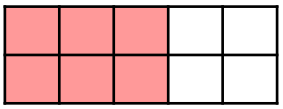

C

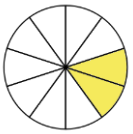

D

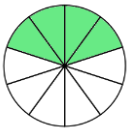

E

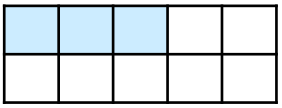

F

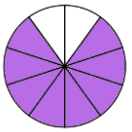

Which representation belongs to Brendan?

3.

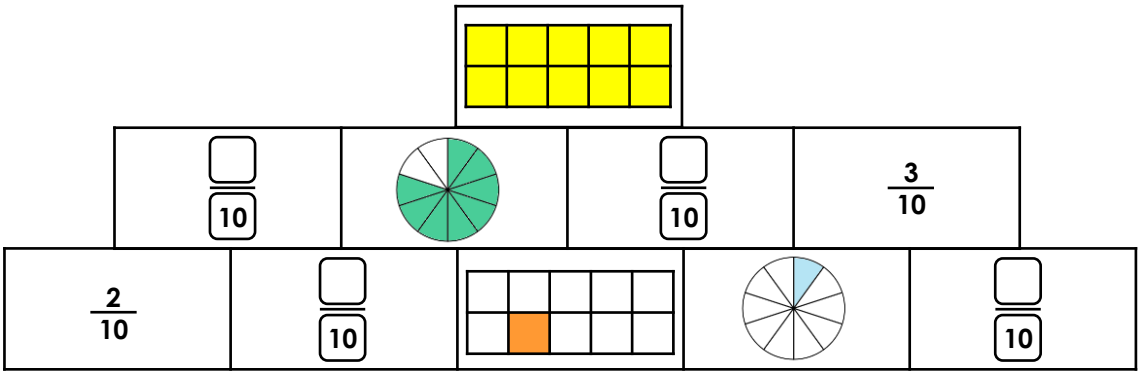

Lucy has made a pyramid of tenths. Each fraction shown in a rectangle is the sum (total) of the fractions in the two rectangles below. Complete the fractions.

© Classroom Secrets Limited 2020

Visit kids.classroomsecrets.co.uk for online games to support learning.

Join our Group: Coronavirus Home Learning Support for Teachers and Parents