Subtract Fractions

1. Match the calculation to the correct answer.

1. $\frac{8}{12} - \frac{4}{12} =$

2. $\frac{6}{12} - \frac{3}{12} =$

3. $\frac{9}{12} - \frac{2}{12} =$

A.

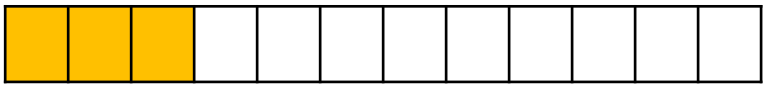

B.

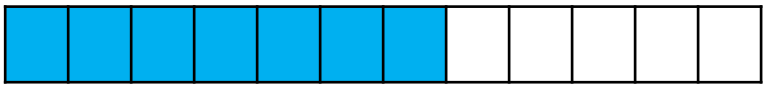

C.

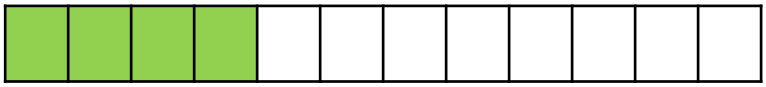

2. Write a number sentence to match the questions below.

A. At my party, Mum cut the pizza into 8 equal slices. She gave $\frac{5}{8}$ of the pizza to Dad and I ate the rest. How much did I eat?

$$\frac{\square}{\square} - \frac{\square}{\square} = \frac{\square}{\square}$$

B. 10 friends went to a party. 8 of them had fruit juice. What fraction of them did not have a drink?

$$\frac{\square}{\square} - \frac{\square}{\square} = \frac{\square}{\square}$$

3. If the answer is $\frac{5}{11}$ what could the question be?

Write down 2 different subtraction calculations that would give this answer.

$$\frac{\square}{11} - \frac{\square}{11} = \frac{5}{11}$$

$$\frac{\square}{11} - \frac{\square}{11} = \frac{5}{11}$$

© Classroom Secrets Limited 2020

Visit kids.classroomsecrets.co.uk for online games to support learning.

Join our Group: Coronavirus Home Learning Support for Teachers and Parents