O'clock and Half Past

1. Match each clock face to the correct time.

A.

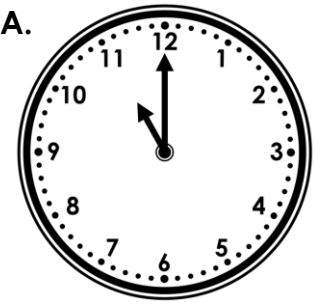

B.

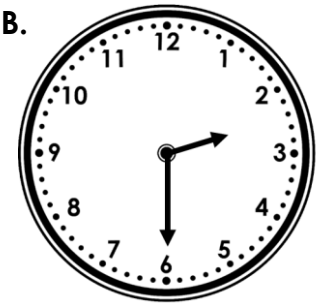

C.

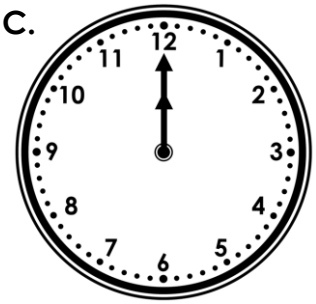

D.

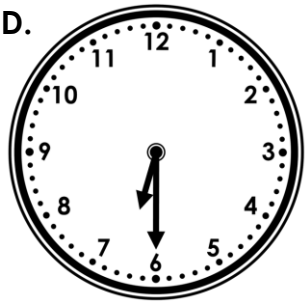

12 o'clock	half past 6	11 o'clock	half past 2

2. Amy thinks all of the clocks below show half past the hour. Is she correct?

A.

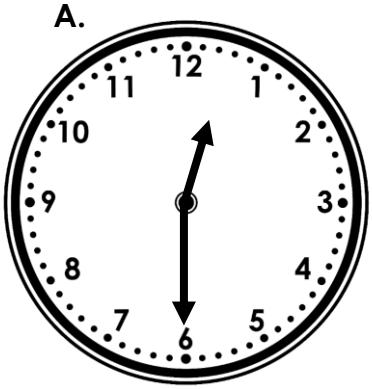

B.

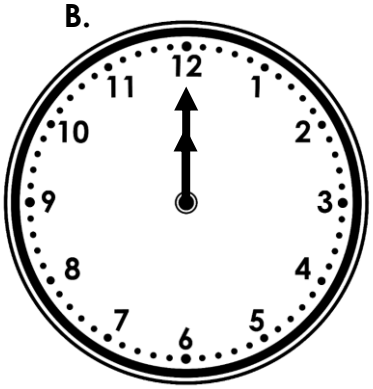

C.

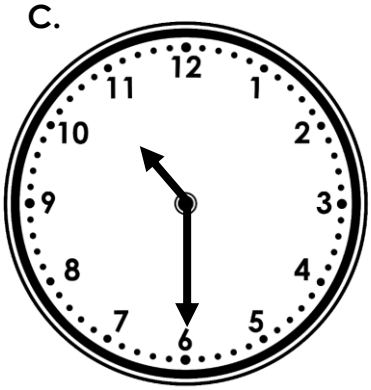

3. What time Terri is thinking of? Draw the correct time on the clock face.

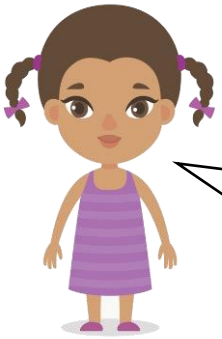

The hour hand is pointing between 9 and 10. The minute hand is pointing to the 6.

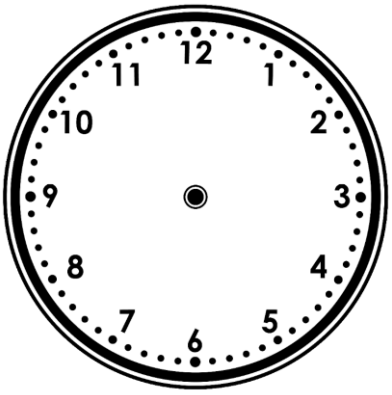

© Classroom Secrets Limited 2020