Measure Mass (kg)

1. Draw a line from the animal to the correct mass.

A.

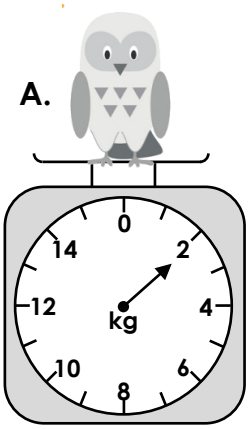

2g

2kg

1kg

B.

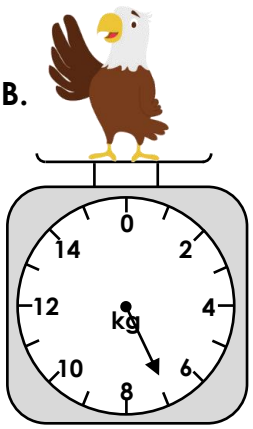

7g

7kg

8kg

2. Put an 'X' in the correct the box to show whether each statement is correct or incorrect.

A.

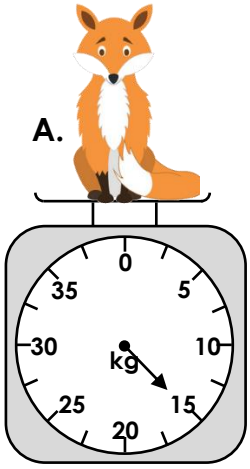

The fox weighs 15kg.

Correct ☐

Incorrect ☐

B.

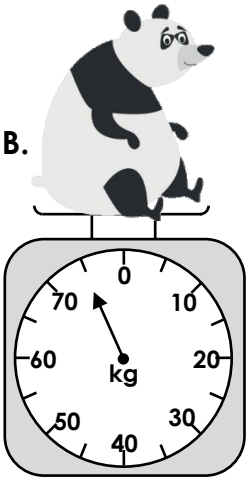

The panda weighs 65kg.

Correct ☐

Incorrect ☐

3. Three farmers are having a pumpkin growing competition. The heaviest pumpkin wins! Write on the ribbons which pumpkin came 1st , 2nd and 3rd.

A.

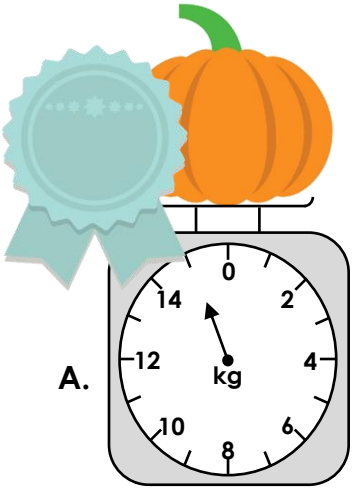

B.

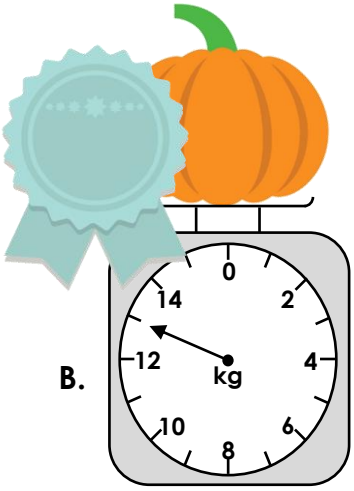

C.

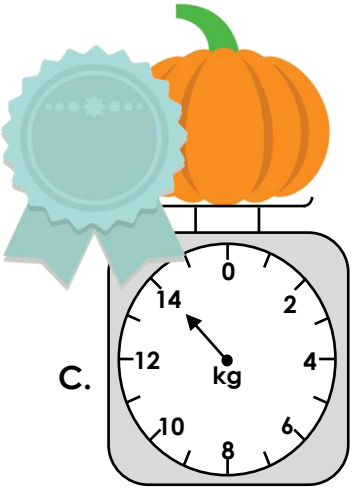

© Classroom Secrets Limited 2020