Make Tally Charts

1. Fill in the missing numbers on the number lines.

A.

0	5		15	20		30		40

B.

25		35	40		50	55		65

VF

2. Circle the mistakes in the number tracks below.

A.

35	40	46	50	55

B.

20	25	30	35	50

C.

65	63	55	50	45

VF

3.

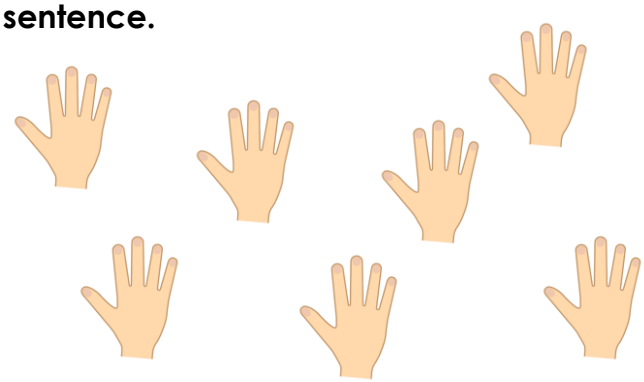

Count in 5s and complete the sentence.

There are ☐ fingers in total.

VF

4. There are 5 flowers in each bunch.

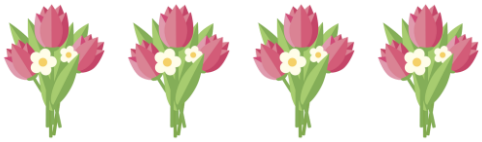

Tom says,

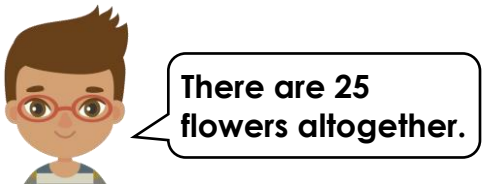

Is he correct? Explain your answer.

R

5.

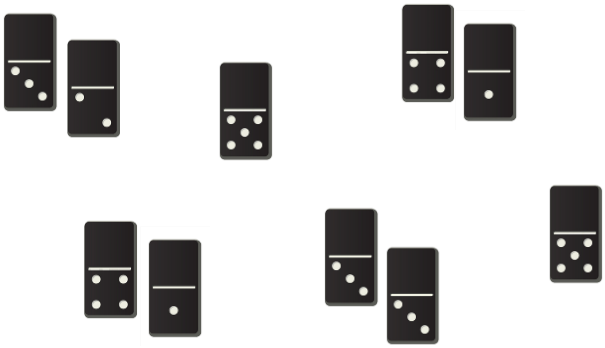

Lucy has sorted her dominoes into groups of 5.

She counts 30 dots in total. Is she correct? Convince me.

R

6. Find the way through the maze by counting forwards in 5s.

start →

10	15	25	5	45
30	20	50	30	25
5	25	30	35	55
50	30	60	40	45
15	20	45	10	50

→ finish

PS

© Classroom Secrets Limited 2021

Make Tally Charts

1. A. 10, 25, 35; B. 30, 45, 60
2. A. 46; B. 50; C. 63
3. 35
4. Tom is incorrect, there are 20 flowers altogether. There are 4 bunches, with 5 flowers in each bunch; 5, 10, 15, 20.
5. Lucy is incorrect because one of the groups has 6 dots, not 5. She has 31 dots in total.
6.

10	15	25	5	45
30	20	50	30	25
5	25	30	35	55
50	30	60	40	45
15	20	45	10	50

© Classroom Secrets Limited 2021