# Counting in 3s

**1. True or false? Each sequence is missing the number 12.**

**A.**

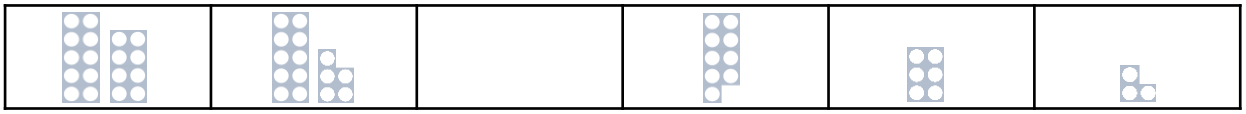

**B.**

| | | | | | |
|---|---|---|---|---|---|
| 9 | | 15 | 18 | 21 | 24 |

**C.**

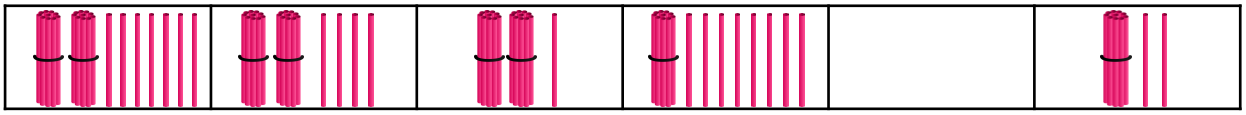

**2. Insert the correct numbers into each sequence.**

**A.**

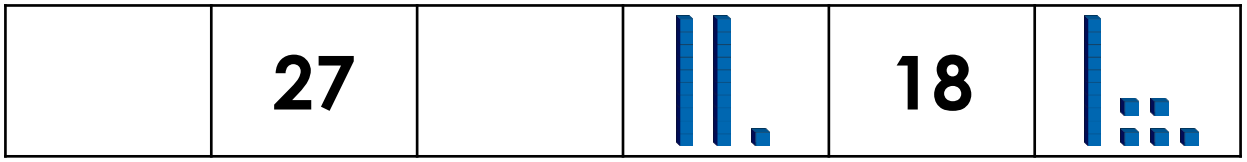


**B.**

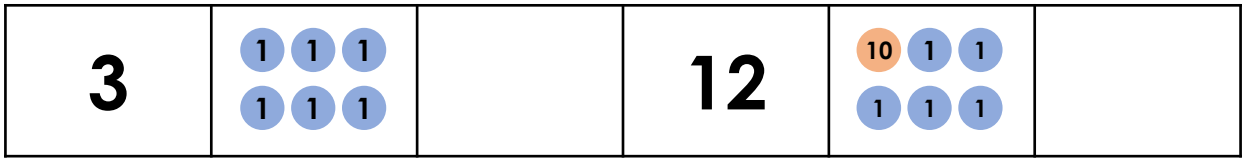


| | | | | |
|---|---|---|---|---|
| 9 | 21 | 24 | 18 | 30 |

**3.**

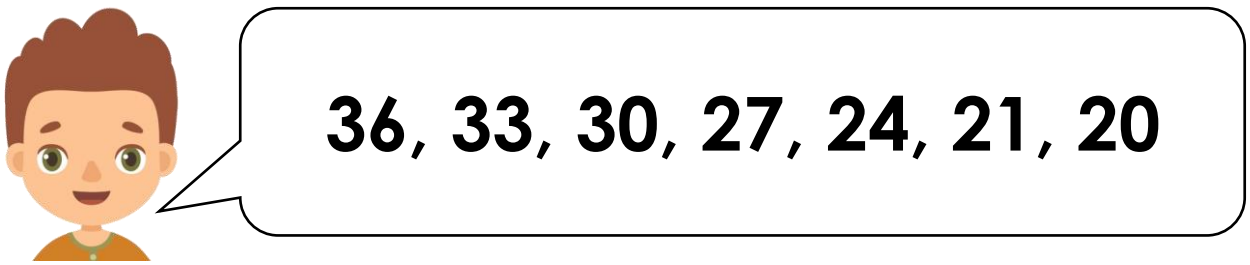

**Steve is counting backwards in 3s.**

**Is he correct? Explain how you know.**

© Classroom Secrets Limited 2020

Visit kids.classroomsecrets.co.uk for online games to support learning.

Join our Group: Coronavirus Home Learning Support for Teachers and Parents