Quarter of a Quantity

1. Write the letters into the spaces below to make two correct statements.

A quarter of ☐ is ☐. A quarter of ☐ is ☐.

A.
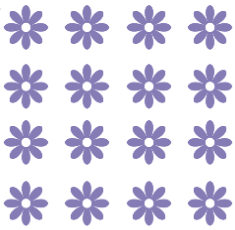

B.
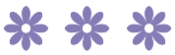

C.
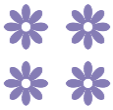

D.
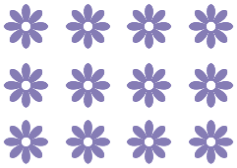

2. Put an 'X' under the container that is a quarter full.

A.
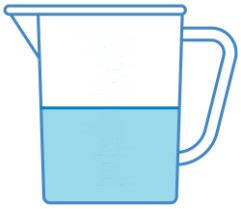

B.
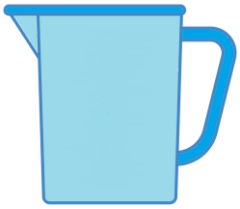

C.
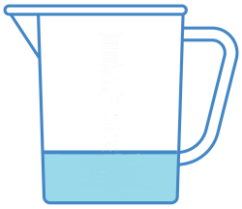

D.
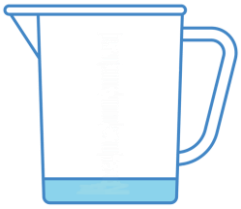

3. Zac and Layla are trying to find the whole. They know that the quarter is 4.

Zac draws,
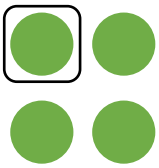

Layla draws,
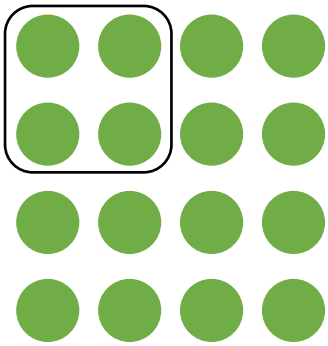

Who do you agree with? Explain your answer.

© Classroom Secrets Limited 2020