Partitioning Numbers

1. Circle all the images that have 6 tens.

A.

C.

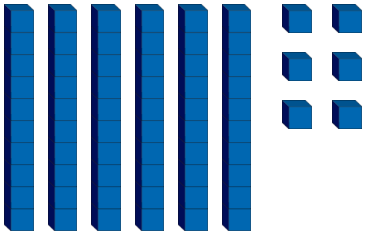

B.

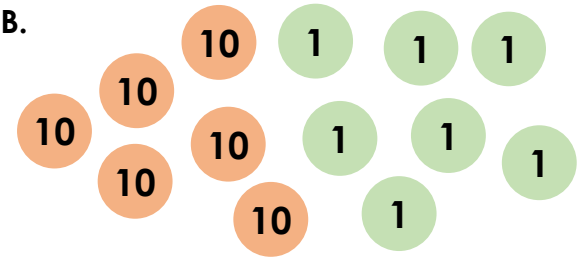

D.

2. Jack is representing numbers with beads. Match the images to the correct numbers.

A.

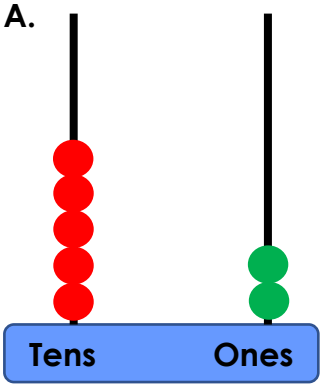

B.

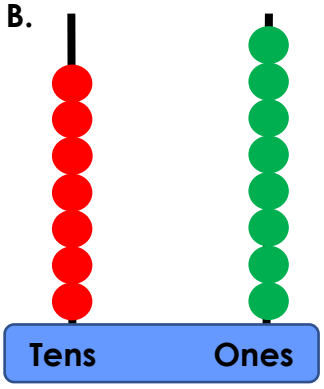

C.

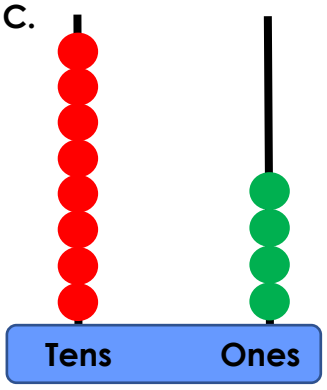

78

84

52

3. Ava has made a number by putting counters on a place value chart. She has lost two counters. Which numbers could she have made? Write three possibilities.

Tens	Ones
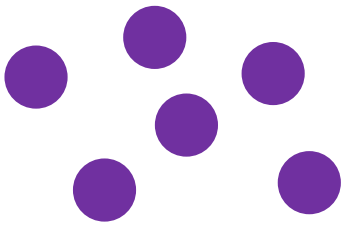	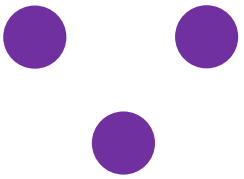

© Classroom Secrets Limited 2020