Describe Turns

Tick the shapes that have been split into quarters.

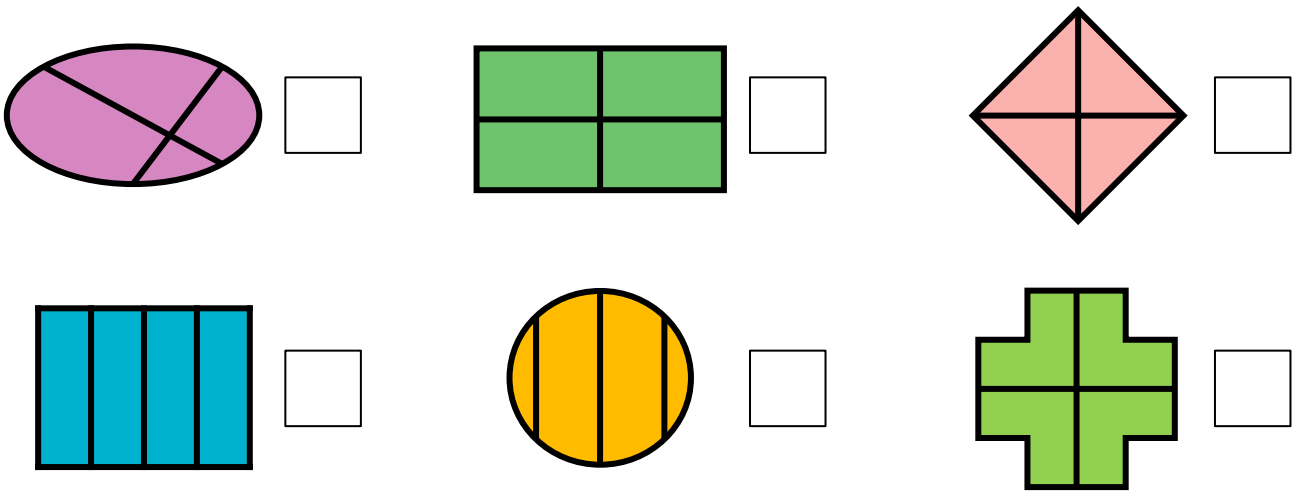

Find two different ways to divide each of these shapes into quarters.

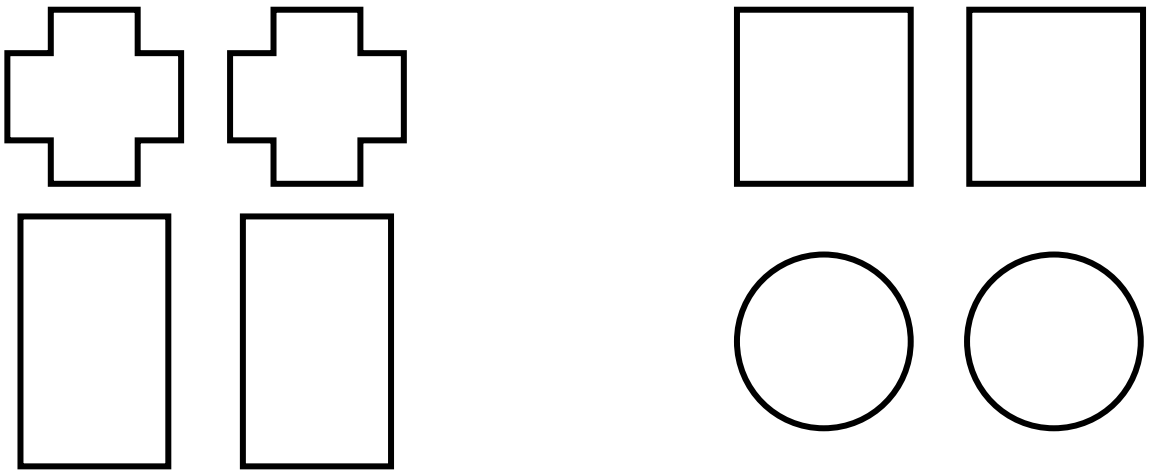

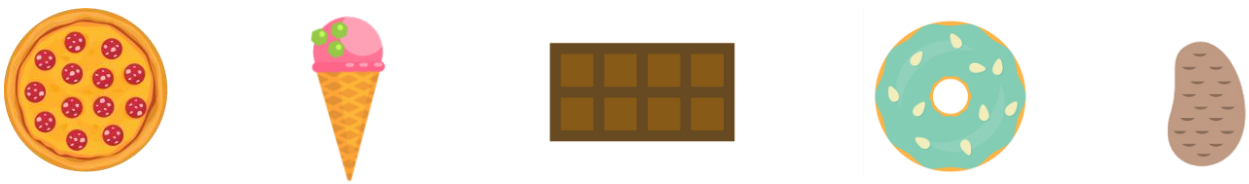

Sort the objects into the groups below.

Can be split into quarters	Cannot be split into quarters

© Classroom Secrets Limited 2021

Describe Turns

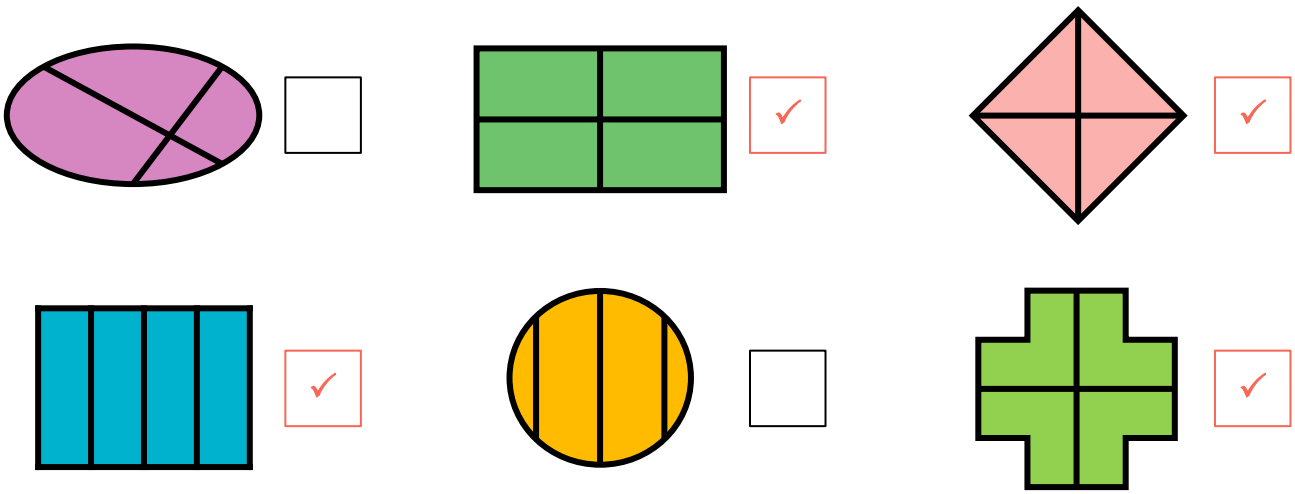

Tick the shapes that have been split into quarters.

Find two different ways to divide each of these shapes into quarters.

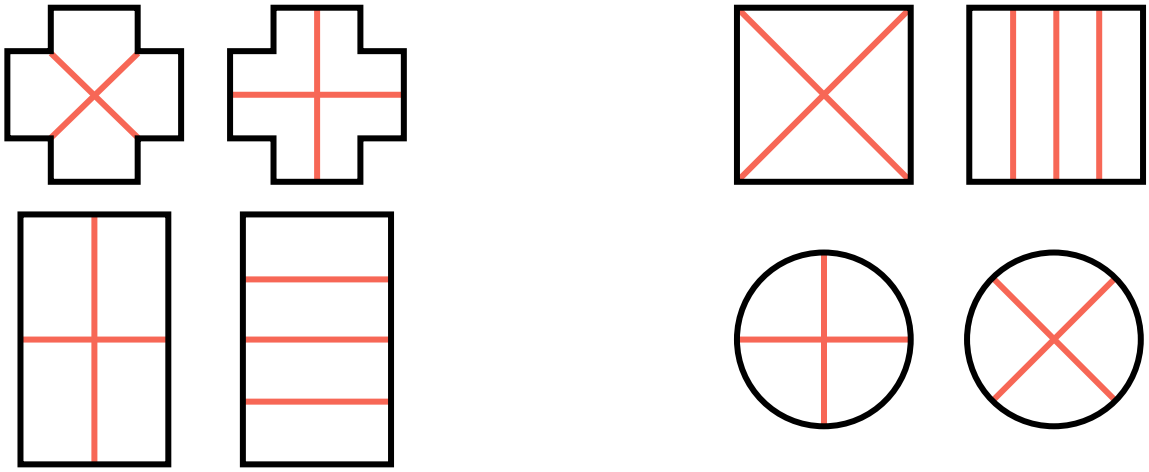

Various answers, for example:

Sort the objects into the groups below.

Can be split into quarters

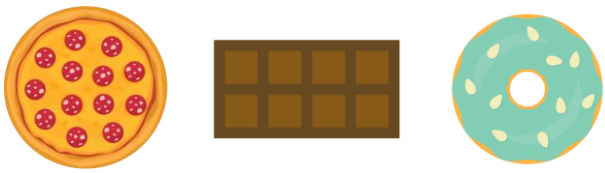

Cannot be split into quarters

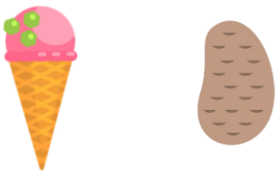

© Classroom Secrets Limited 2021